Varied Fluency
Step 2: Describe Position 1

National Curriculum Objectives:

Mathematics Year 1: (1P2) Describe position, direction and movement, including whole, half, quarter and three quarter turns

Differentiation:

Developing Questions to support describing the position of shapes or objects after one movement using the language: up, down, left and right.
Expected Questions to support describing the position of shapes or objects after two movements using the language: up, down, left and right
Greater Depth Questions to support describing the position of shapes or objects after two movements moving more than one place using the language: up, down, left and right

More Year 1 Position and Direction resources.

Did you like this resource? Don't forget to review it on our website.

© Classroom Secrets Limited 2018

Describe Position 1

1a.

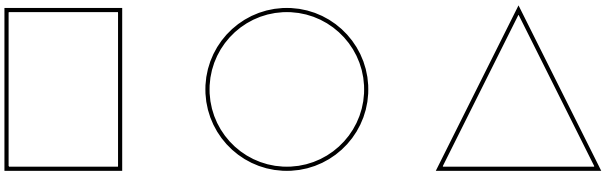

Colour the shape to the left of the circle.

D VF

Describe Position 1

1b.

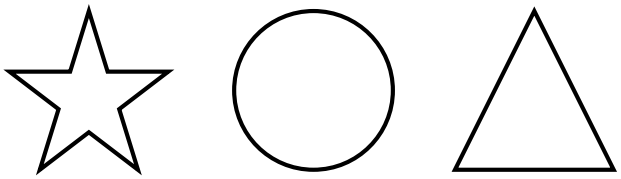

Colour the shape to the right of the star.

D VF

2a.

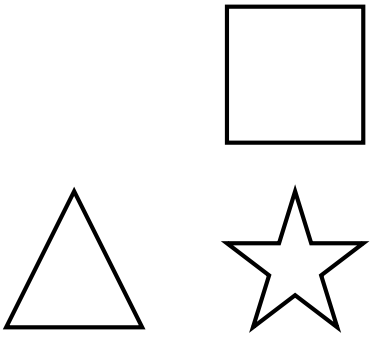

Circle the shape that is up from the star.

D VF

2b.

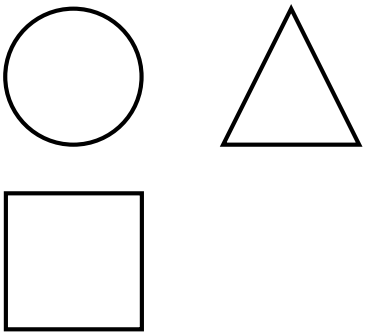

Circle the shape that is down from the circle.

D VF

3a.

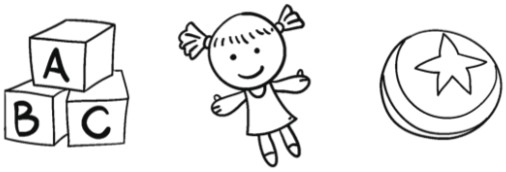

True or false?
The doll is to the right of the blocks.

D VF

3b.

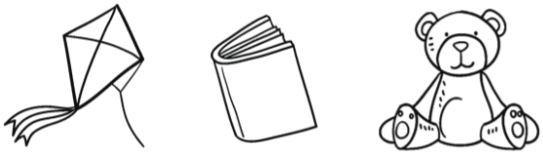

True or false?
The book is to the left of the teddy.

D VF

4a. Which colour car is down from the red car?

blue 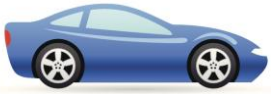

red 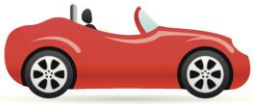

yellow 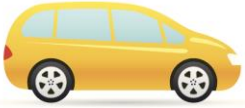

D VF

4b. Which colour car is up from the green car?

pink 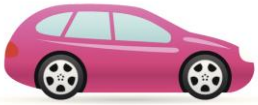

green 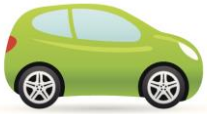

black 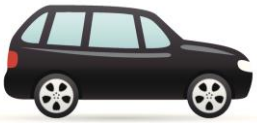

D VF

© Classroom Secrets Limited 2018

Describe Position 1

5a.

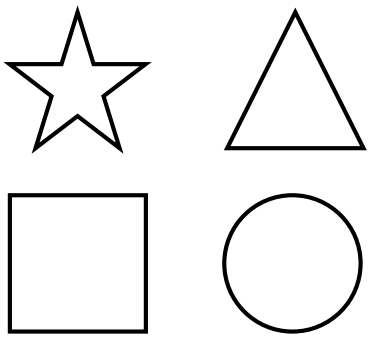

Colour the shape one place right and one place up from the square.

VF

Describe Position 1

5b.

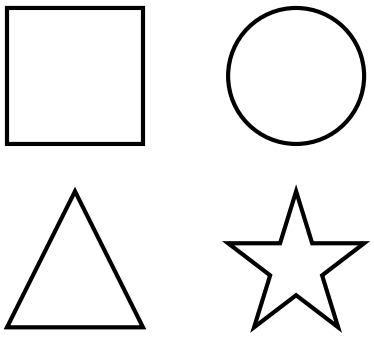

Colour the shape one place left and one place down from the circle.

VF

6a.

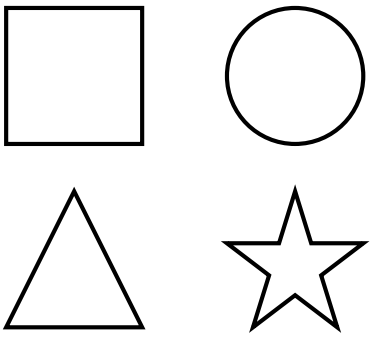

Circle the shape that is one place down and one place right from the square.

VF

6b.

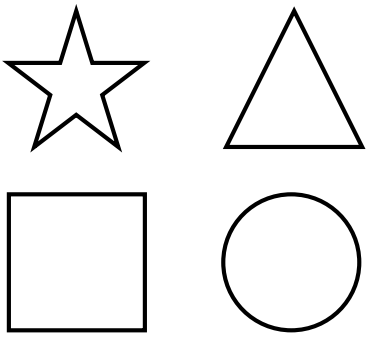

Circle the shape that is one place up and one place left from the circle.

VF

7a. True or false?

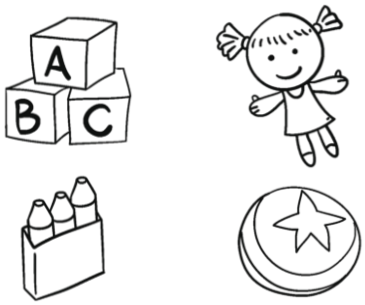

The blocks are to the left of the doll and down from the crayons.

VF

7b. True or false?

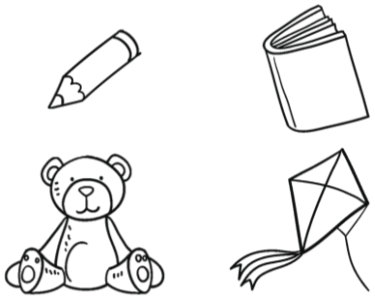

The kite is to the right of the teddy and down from the book.

VF

8a. Which colour car is up from the purple car and left of the red car?

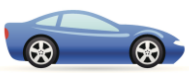

blue

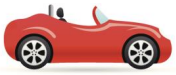

red

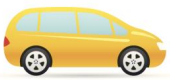

yellow

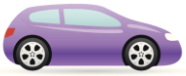

purple

VF

8b. Which colour car is up from the pink car and right of the white car?

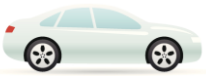

white

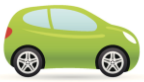

green

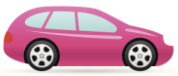

pink

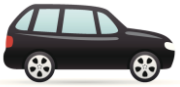

black

VF

© Classroom Secrets Limited 2018

Describe Position 1

9a.

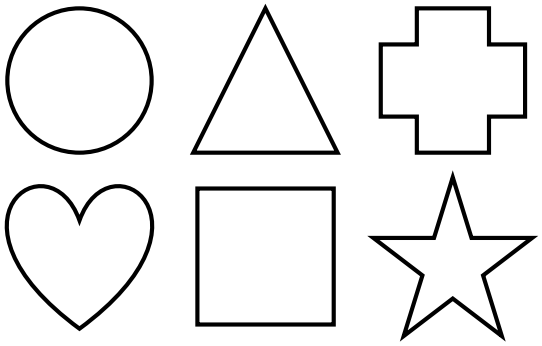

Colour the shape two places left and one place up from the heart.

GD VF

Describe Position 1

9b.

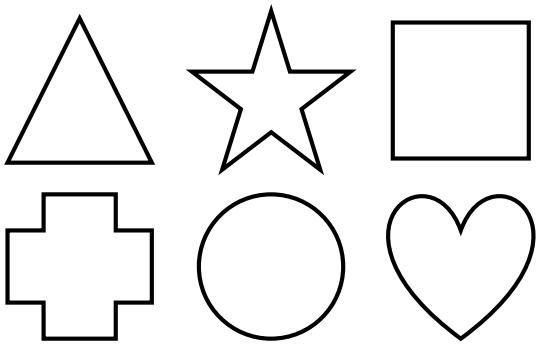

Colour the shape two places right and one place down from the triangle.

GD VF

10a.

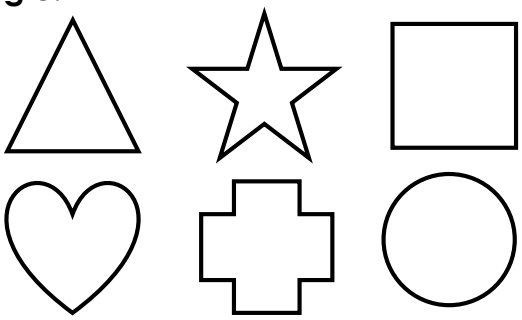

Circle the shape that is one place down and two places right from the triangle.

GD VF

10b.

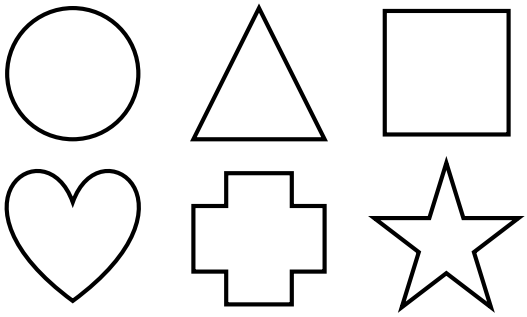

Circle the shape that is one place up and two places left from the star.

GD VF

11a. True or false?

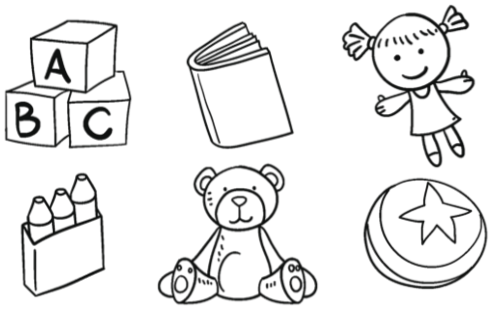

The doll is two places right of the blocks and one down from the ball.

GD VF

11b. True or false?

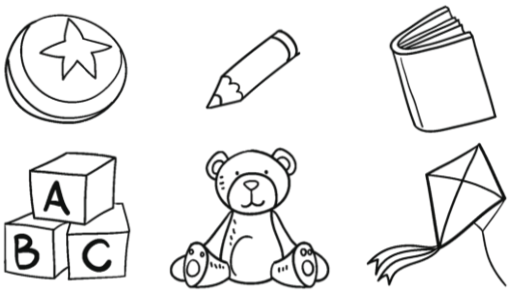

The kite is two places left of the teddy and one down from the book.

GD VF

12a. Which colour car is one up from the green car and two left of the black?

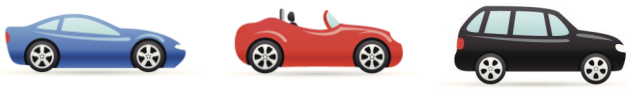

blue red black

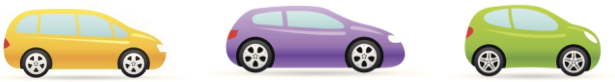

yellow purple green

GD VF

12b. Which colour car is one down from the pink car and two right of the white?

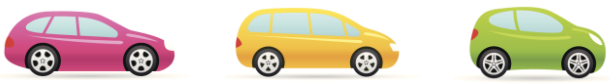

pink yellow green

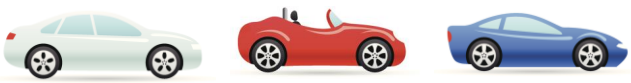

white red blue

GD VF

© Classroom Secrets Limited 2018

Varied Fluency
Describe Position 1

Developing
1a. Rectangle
2a. Square
3a. True
4a. Yellow

Expected
5a. Triangle
6a. Star
7a. False, the blocks are to the left of the doll and up from the crayons.
8a. Blue

Greater Depth
9a. Circle
10a. Circle
11a. False, the doll is two places right of the blocks and one up from the ball.
12a. Blue

Varied Fluency
Describe Position 1

Developing
1b. Circle
2b. Square
3b. True
4b. Pink

Expected
5b. Triangle
6b. Star
7b. True
8b. Green

Greater Depth
9b. Heart
10b. Circle
11b. False, the kite is one place right of the teddy and one down from the book.
12b. Blue

© Classroom Secrets Limited 2018