Year 1 – Summer Block 3 – Position and Direction – Describe Position 1

About This Resource:

This PowerPoint has been designed to support your teaching of this small step. It includes a starter activity and an example of each question from the Varied Fluency and Reasoning and Problem Solving resources also provided in this pack. You can choose to work through all examples provided or a selection of them depending on the needs of your class.

National Curriculum Objectives:

Mathematics Year 1: (1P2) Describe position, direction and movement, including whole, half, quarter and three quarter turns

More Year 1 Position and Direction resources.

Did you like this resource? Don't forget to review it on our website.

CLASSROOM Secrets
© Classroom Secrets Limited 2018

Step 2: Describe Position 1

© Classroom Secrets Limited 2018

Introduction

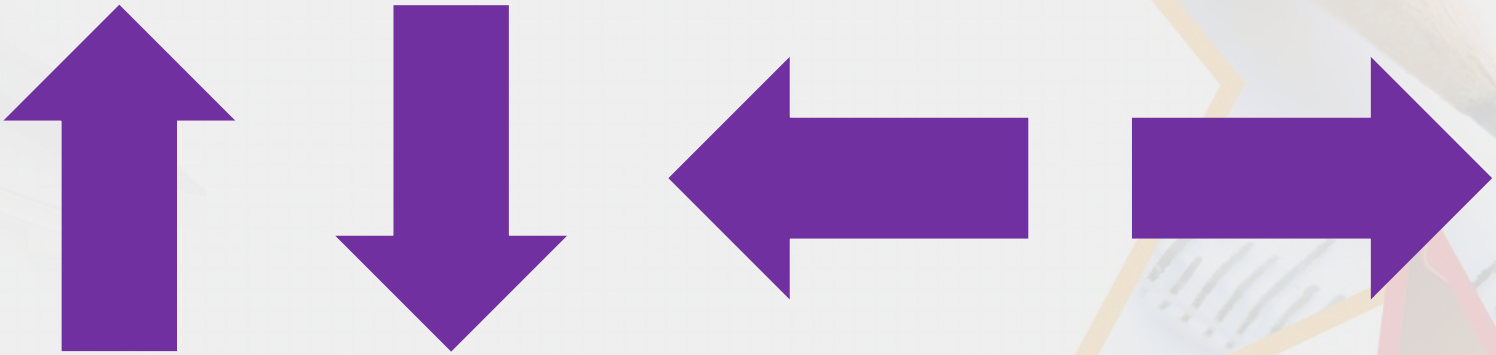

Match the labels to the direction of the arrows.

up | left | down | right

© Classroom Secrets Limited 2018

Introduction

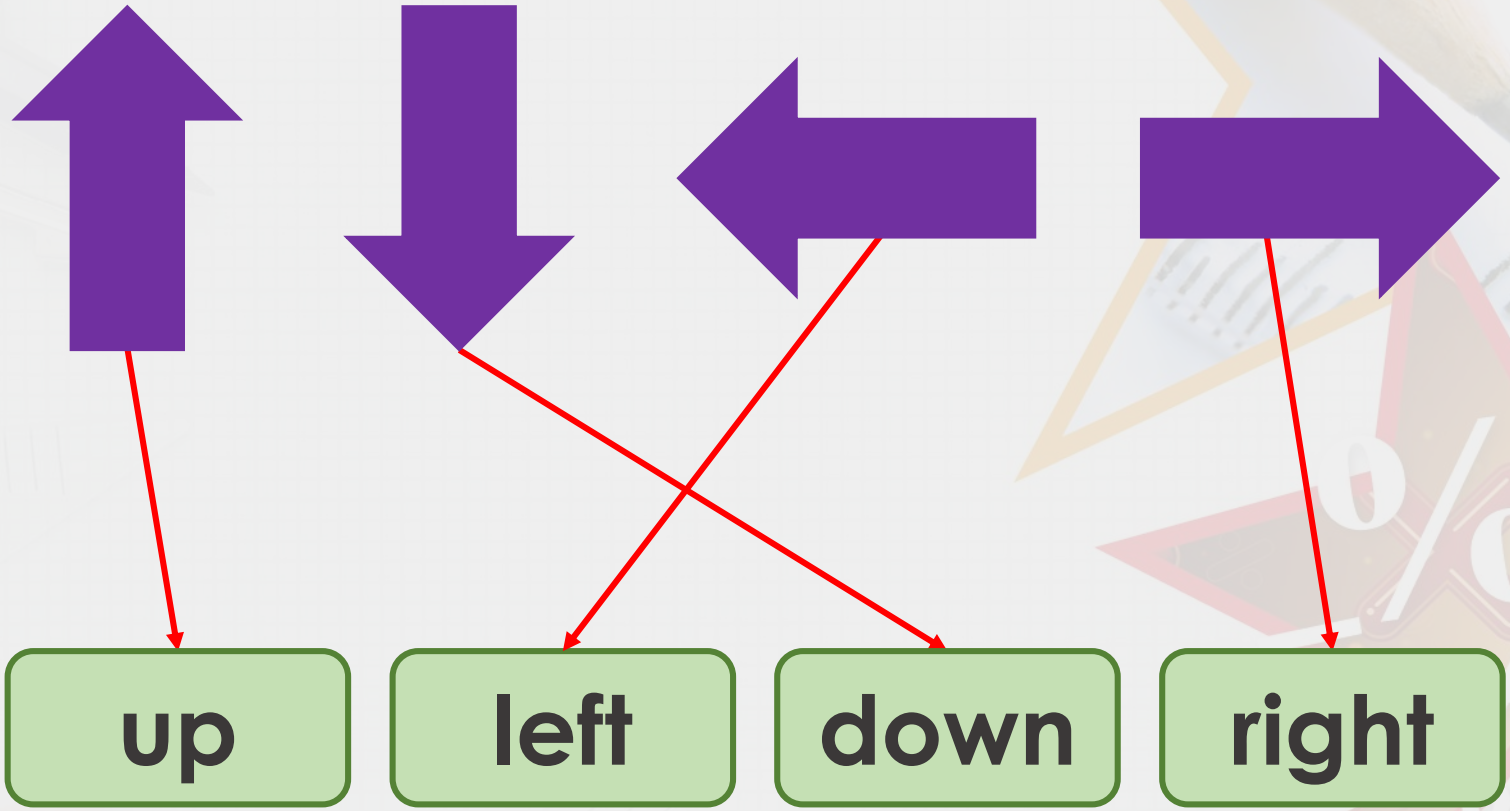

Match the labels to the direction of the arrows.

© Classroom Secrets Limited 2018

Varied Fluency 1

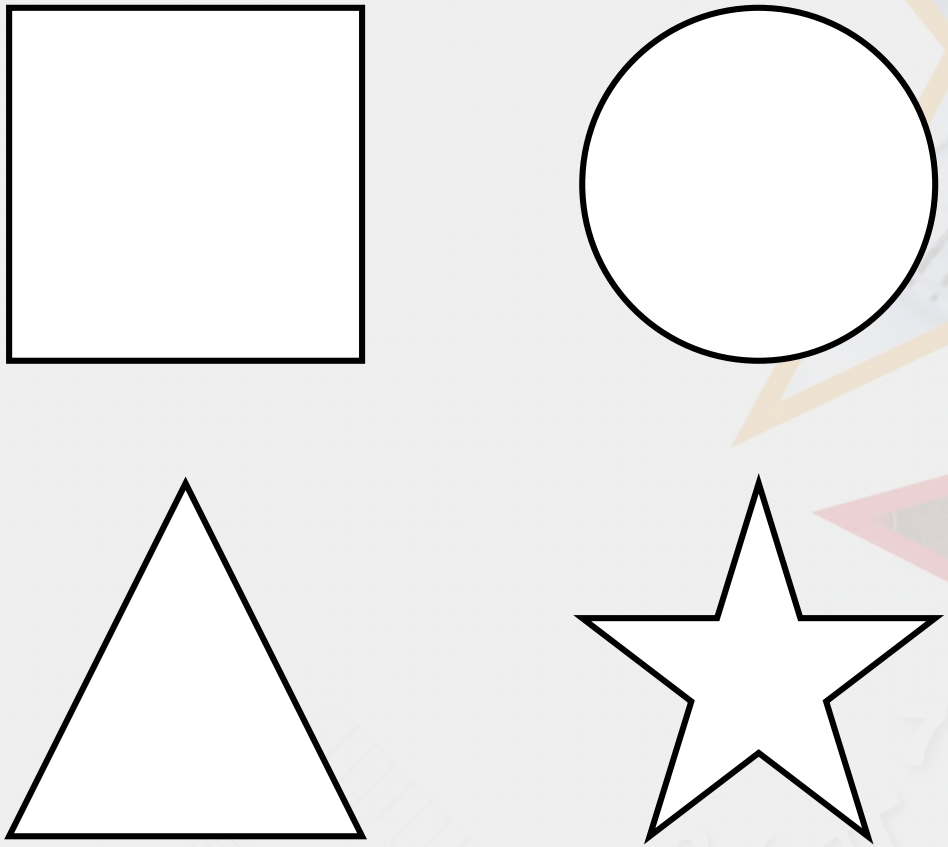

Colour the shape one place to the left and one place down from the circle.

CLASSROOM Secrets
© Classroom Secrets Limited 2018

Varied Fluency 1

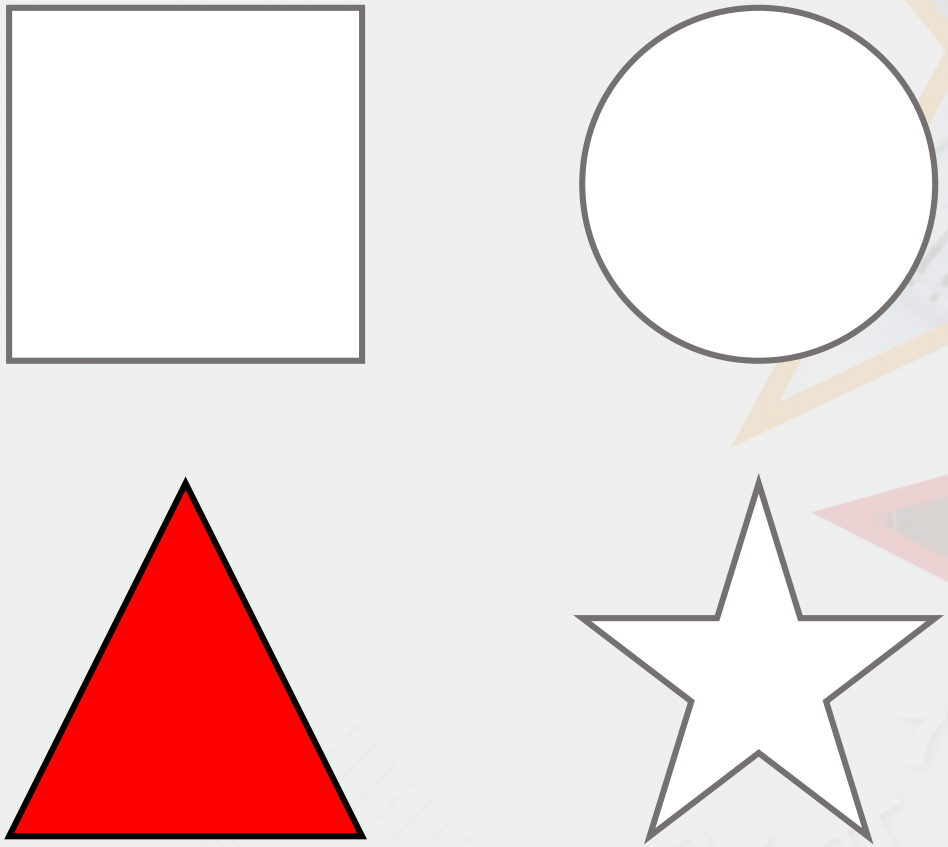

Colour the shape one place to the left and one place down from the circle.

© Classroom Secrets Limited 2018

Varied Fluency 2

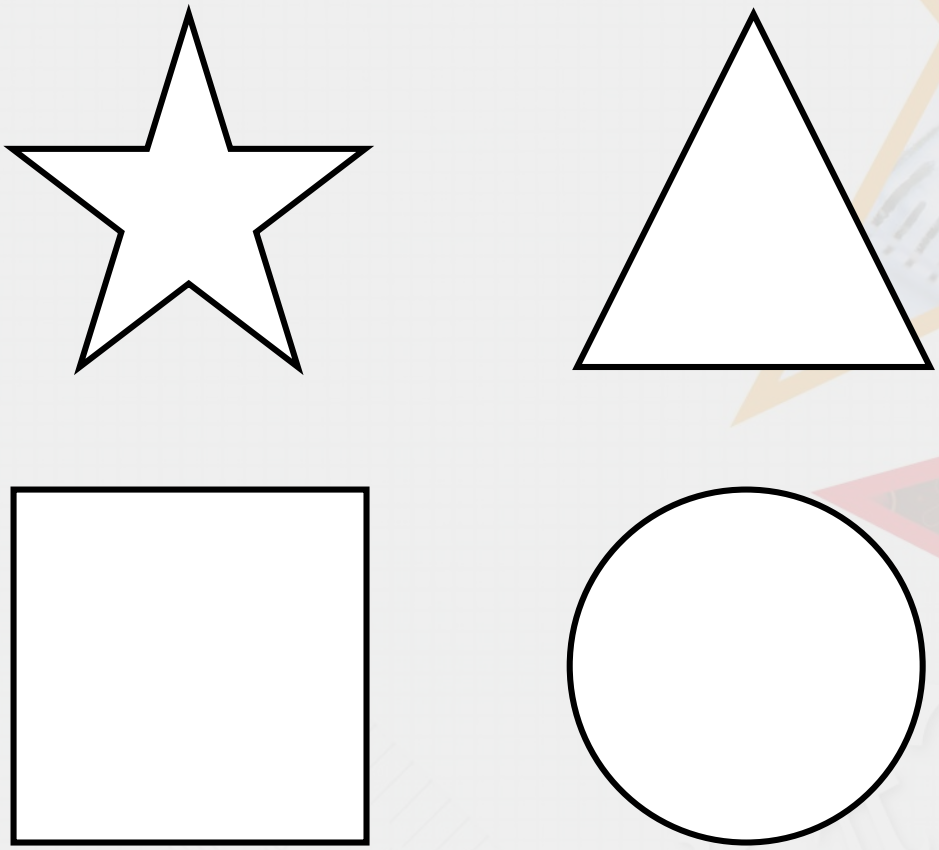

Circle the shape that is one place right and one place up from the square.

© Classroom Secrets Limited 2018

Varied Fluency 2

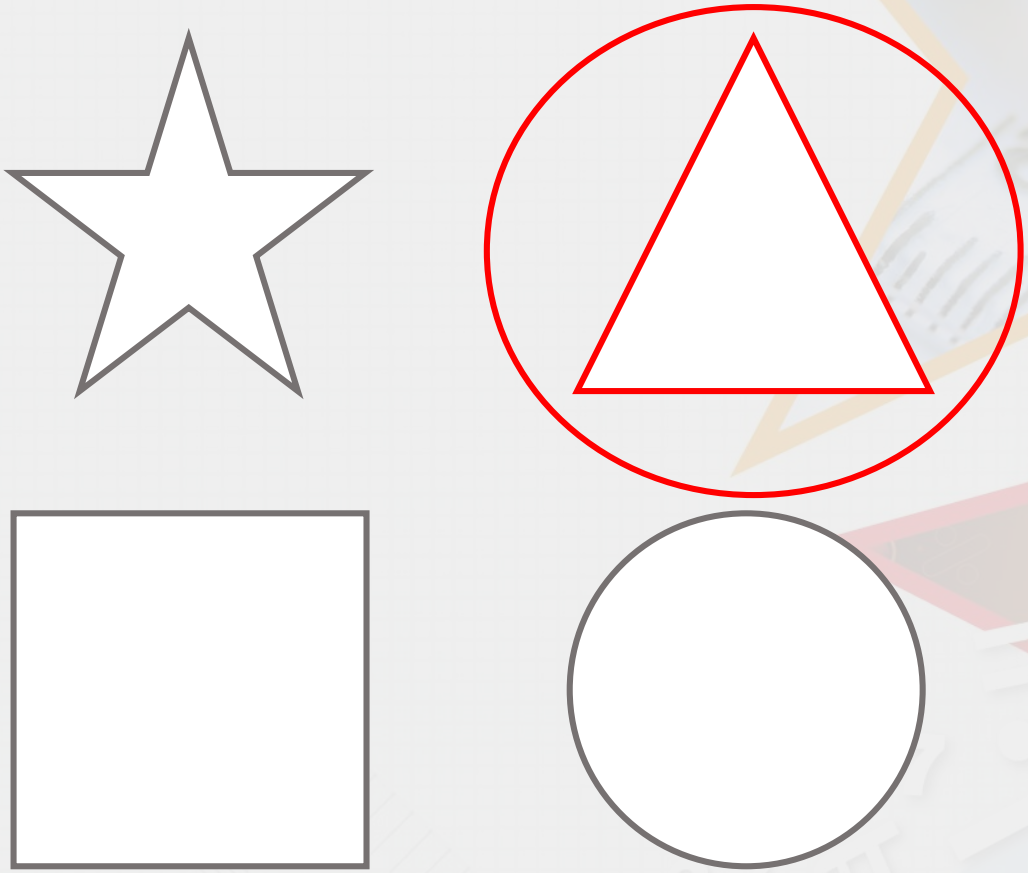

Circle the shape that is one place right and one place up from the square.

CLASSROOM Secrets
© Classroom Secrets Limited 2018

Varied Fluency 3

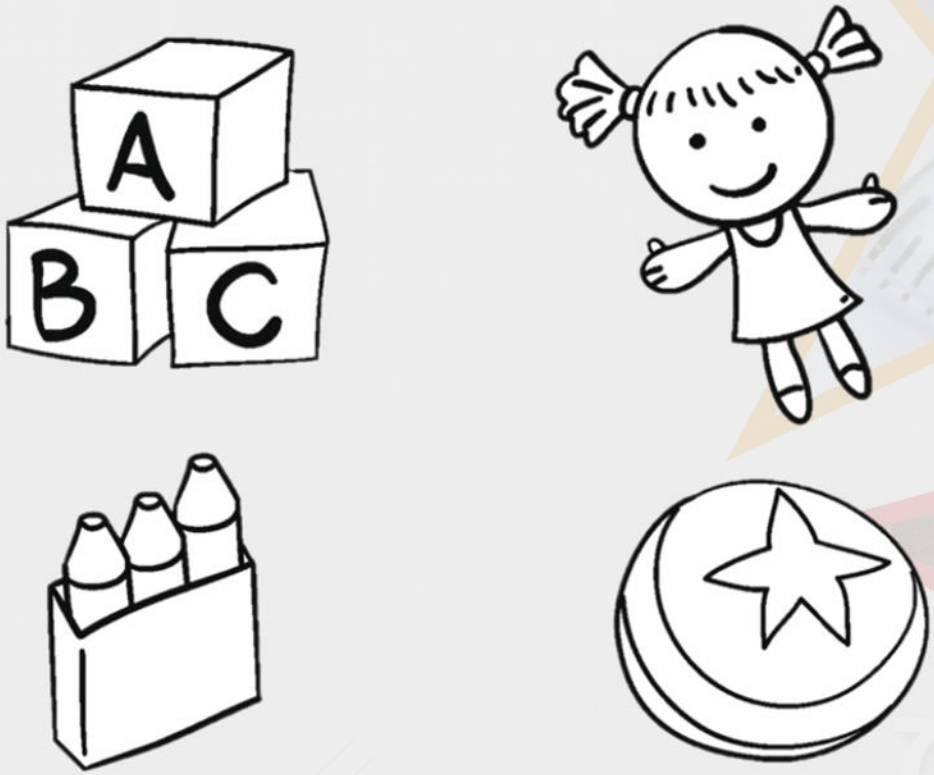

True or false?
The doll is up from the ball and to the left of the blocks.

CLASSROOM Secrets
© Classroom Secrets Limited 2018

Varied Fluency 3

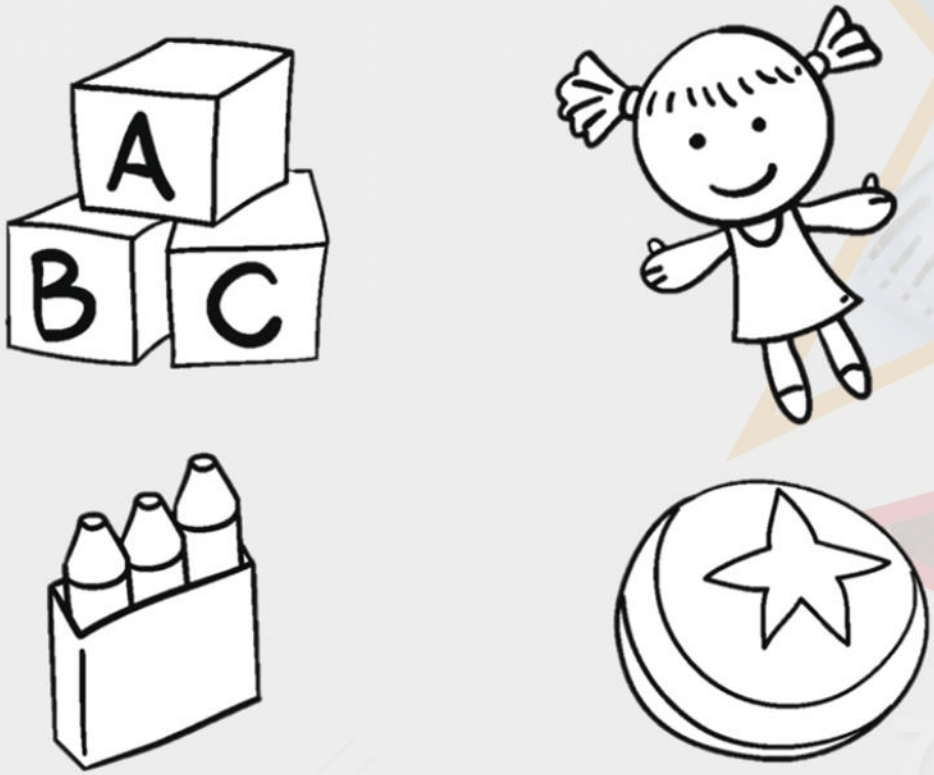

True or false?
The doll is up from the ball and to the left of the blocks.

False, the doll is up from the ball and to the right of the blocks.

CLASSROOM Secrets
© Classroom Secrets Limited 2018

Varied Fluency 4

Which colour car is right of the blue car and down from the red?

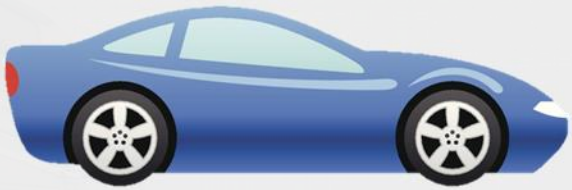

blue

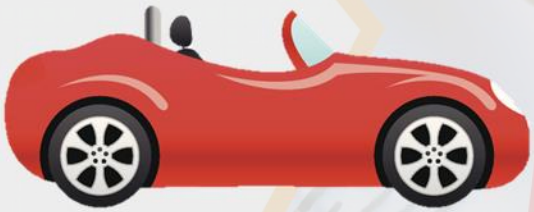

red

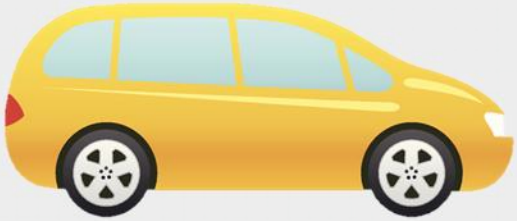

yellow

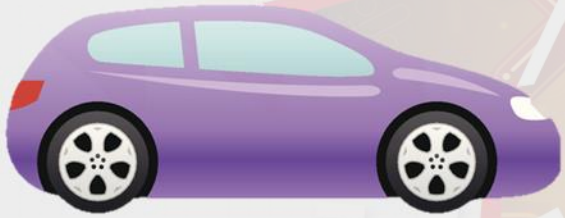

purple

CLASSROOM Secrets
© Classroom Secrets Limited 2018

Varied Fluency 4

Which colour car is right of the blue car and down from the red?

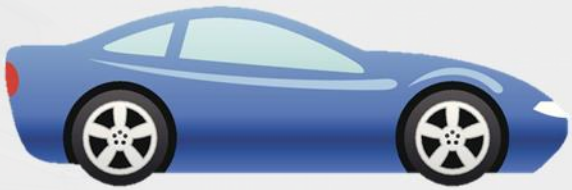

blue

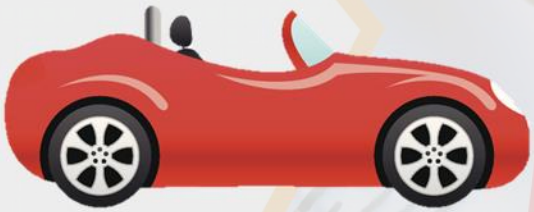

red

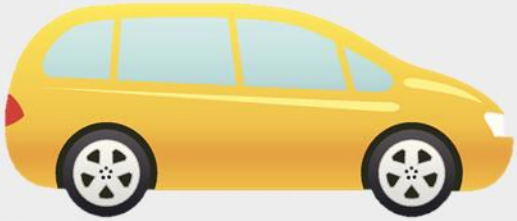

yellow

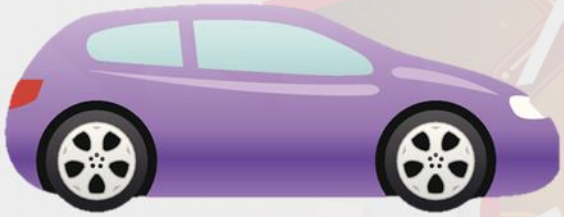

purple

CLASSROOM Secrets
© Classroom Secrets Limited 2018

Problem Solving 1

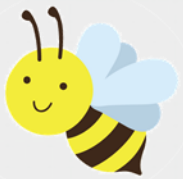

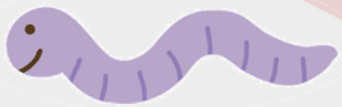

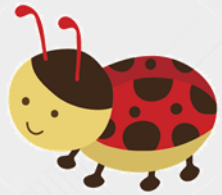

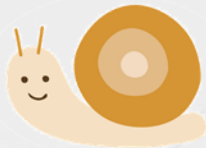

Fill in the gaps using the word bank.

up	down	left	right

The worm is _____ of the bee and _____ from the snail.

The ladybird is _____ from the bee and _____ of the snail.

CLASSROOM Secrets
© Classroom Secrets Limited 2018

Problem Solving 1

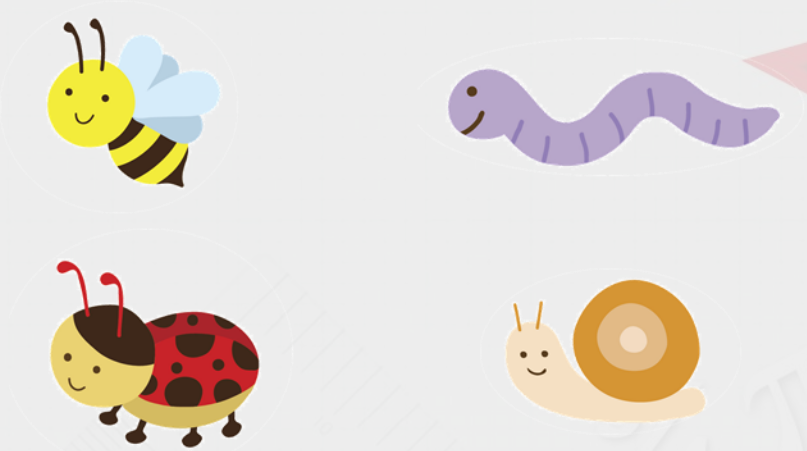

Fill in the gaps using the word bank.

up	down	left	right

The worm is right of the bee and up from the snail.

The ladybird is down from the bee and left of the snail.

CLASSROOM Secrets
© Classroom Secrets Limited 2018

Problem Solving 2

I am one place left and one place down from Beth.

Who am I?

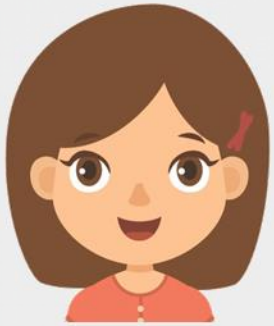

Penny

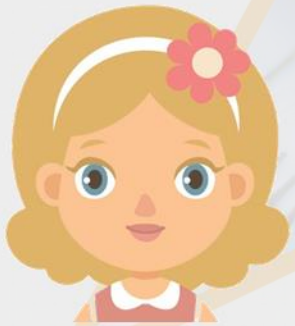

Beth

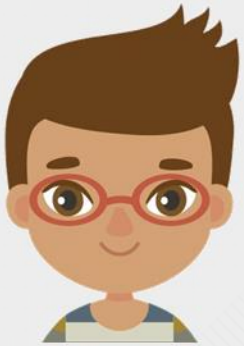

Carlos

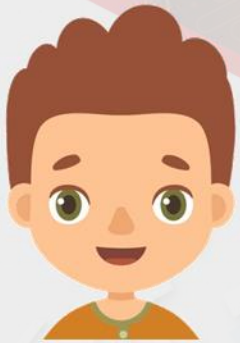

Jake

CLASSROOM Secrets
© Classroom Secrets Limited 2018

Problem Solving 2

I am one place left and one place down from Beth.

Who am I?

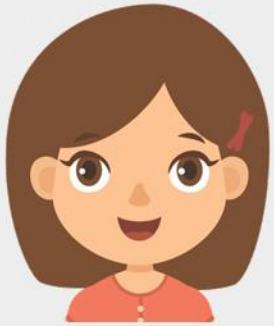

Penny

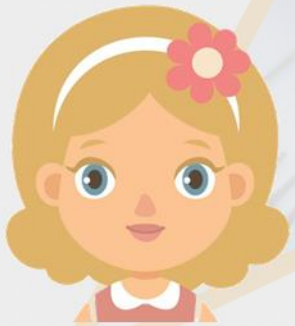

Beth

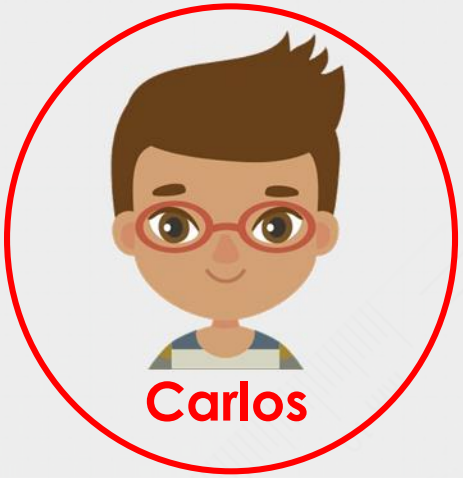

Carlos

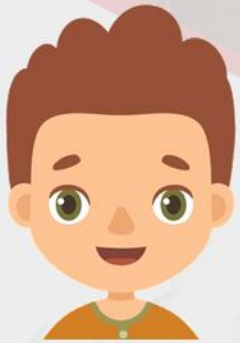

Jake

CLASSROOM Secrets
© Classroom Secrets Limited 2018

Reasoning 1

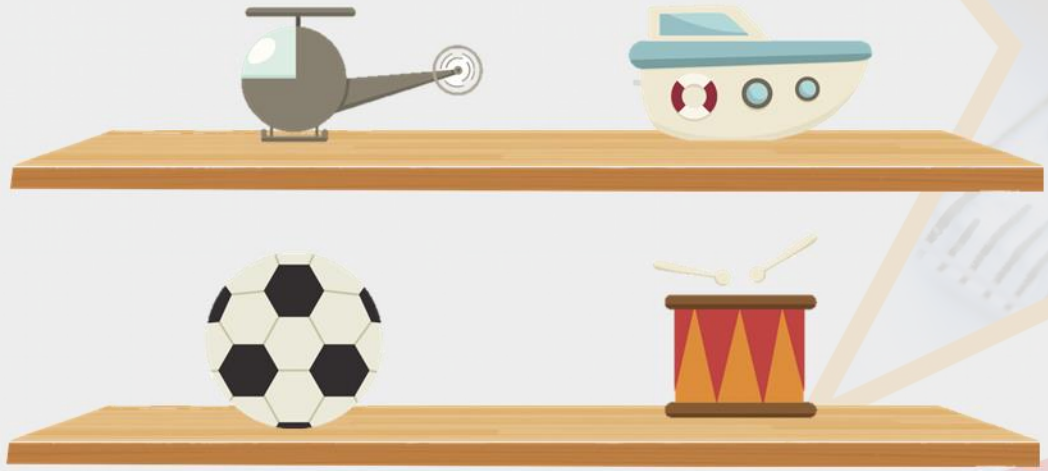

Tim says he put his football on the right of the drum and down from the boat.

Is he correct?

Explain how you know.

© Classroom Secrets Limited 2018

Reasoning 1

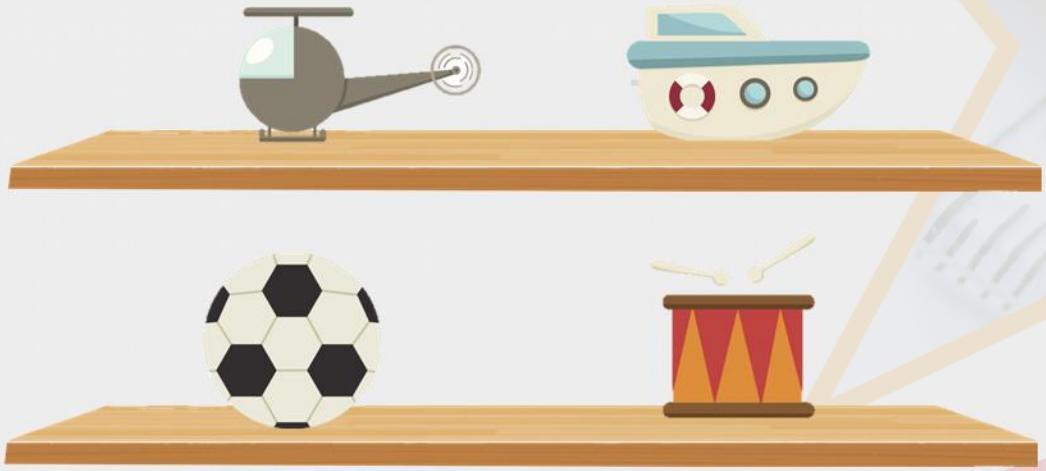

Tim says he put his football on the right of the drum and down from the boat.

Is he correct?

Explain how you know.

Tim is not correct because…

CLASSROOM Secrets
© Classroom Secrets Limited 2018

Reasoning 1

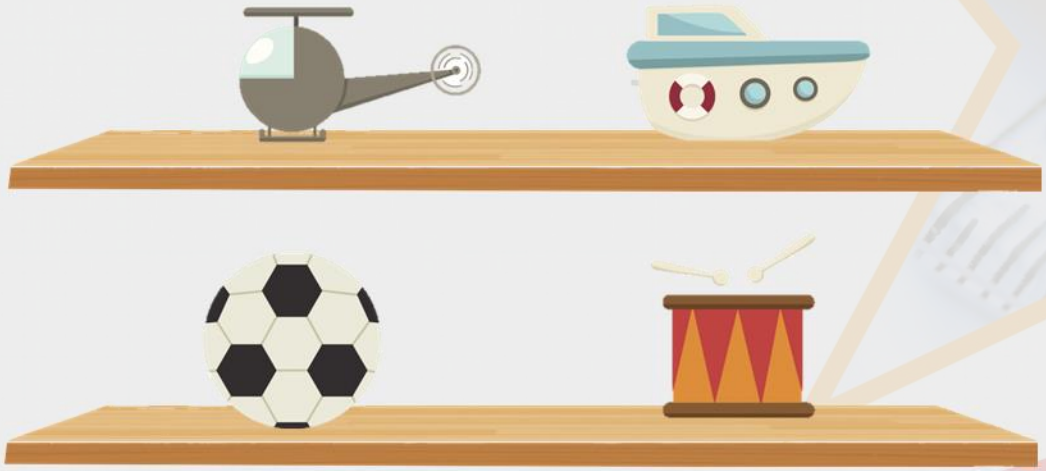

Tim says he put his football on the right of the drum and down from the boat.

Is he correct?

Explain how you know.

Tim is not correct because the football is on the left of the drum.

CLASSROOM Secrets
© Classroom Secrets Limited 2018